Name _____

Fourths

Common Core **COMMON CORE STANDARD—1.G.A.3**
Reason with shapes and their attributes.

Circle the shapes that show fourths.

1. 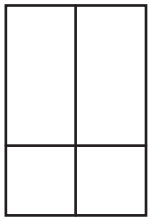

2. 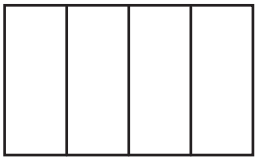

3. 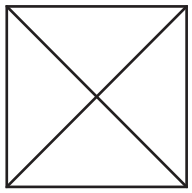

4. 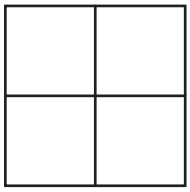

5. 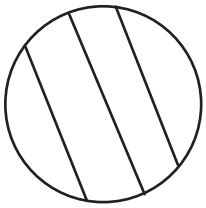

6. 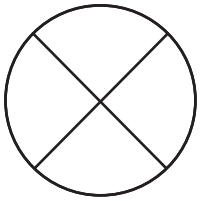

Problem Solving Real World

Solve.

7.

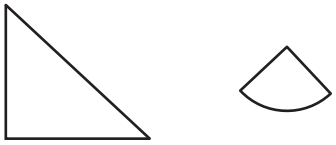

Chad drew a picture to show a quarter of a circle. Which shape did Chad draw? Circle it.

8. WRITE Math Draw two squares. Draw lines to show fourths. Color a fourth of the first square. Color the second square to show a whole.

© Houghton Mifflin Harcourt Publishing Company

Lesson Check (1.G.A.3)

1.

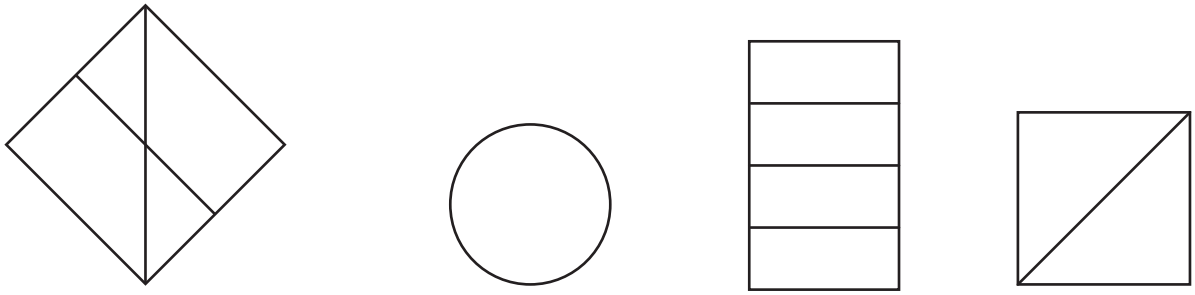

Circle the shape that shows fourths.

Spiral Review (1.MD.C.4, 1.G.A.2)

2.

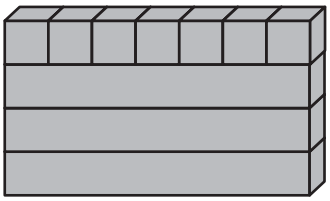

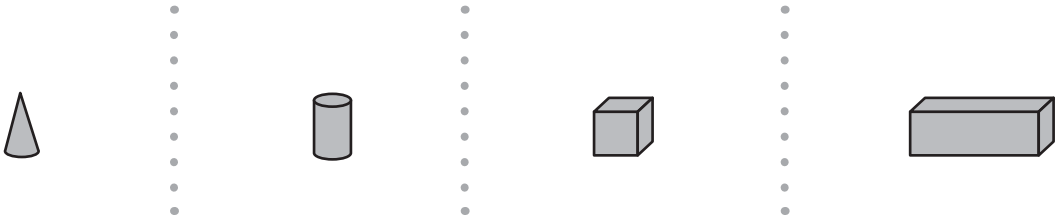

What shapes did Leila use to build the wall? Circle the shapes she used.

3.

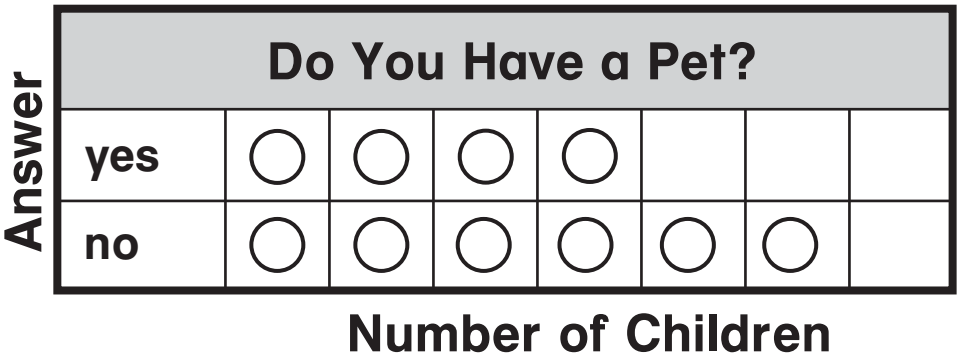

Use the graph to answer the question. How many fewer children answered **yes** than **no**?

____ fewer children

© Houghton Mifflin Harcourt Publishing Company

FOR MORE PRACTICE GO TO THE Personal Math Trainer