Name _____

Equal or Unequal Parts

Common Core **COMMON CORE STANDARD—1.G.A.3**
Reason with shapes and their attributes.

Color the shapes that show unequal shares.

1.

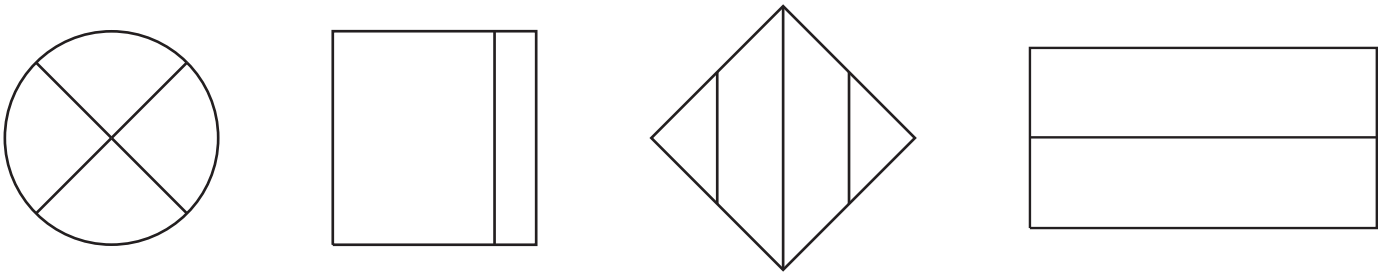

Color the shapes that show equal shares.

2.

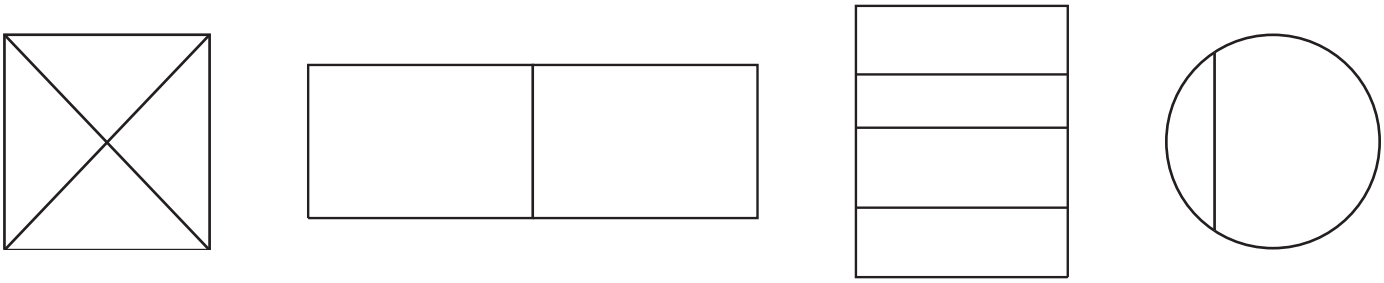

Problem Solving Real World

Draw lines to show the parts.

3.

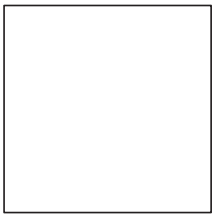

4 equal shares

4. WRITE Math Draw two rectangles. Draw lines on one rectangle to show equal parts. Draw lines on the other rectangle to show unequal parts.

© Houghton Mifflin Harcourt Publishing Company

Lesson Check (1.G.A.3)

1.

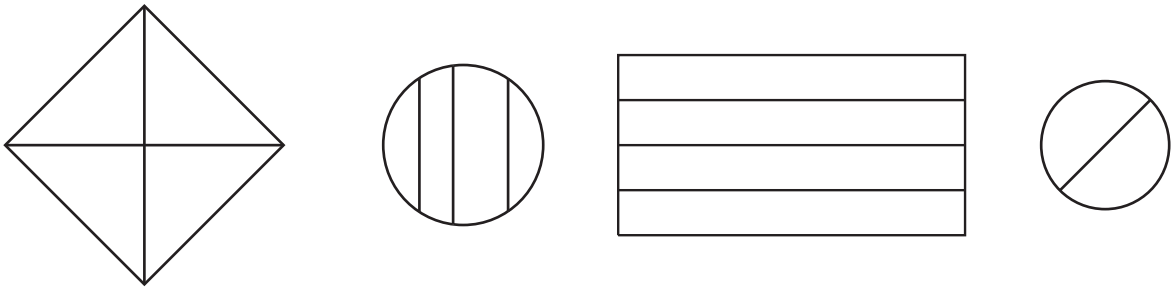

Color the shape that shows unequal shares.

Spiral Review (1.MD.C.4)

2.

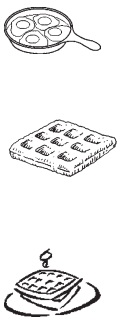

Which food did the most children choose? Circle your answer.

Our Favorite Breakfast		Total
eggs	IIII	4
waffles	III	3
pancakes	~~IIII~~ I	6

3. Use the graph. How many children chose 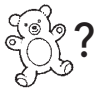 ?

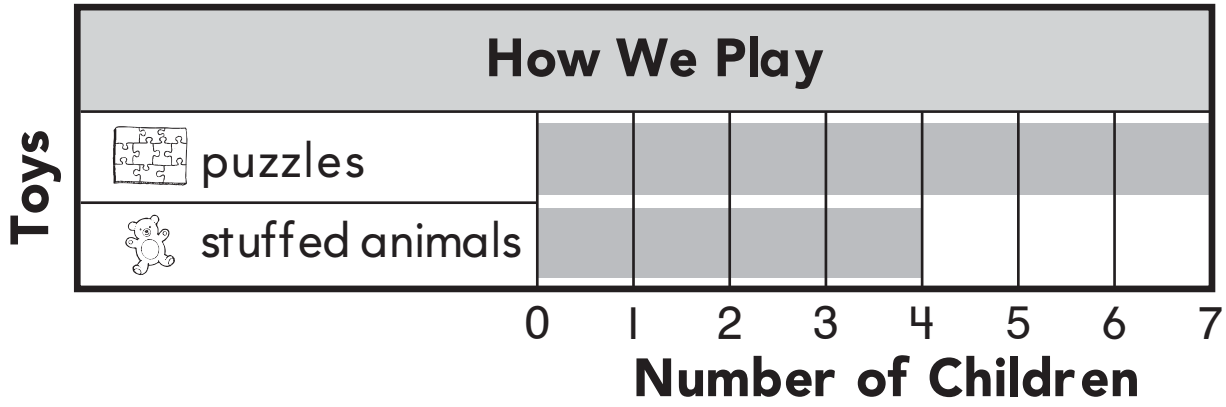

____ children

© Houghton Mifflin Harcourt Publishing Company

FOR MORE PRACTICE GO TO THE Personal Math Trainer