Name _____

Use Pictures and Subtraction to Compare

Common Core
COMMON CORE STANDARD—1.OA.D.8
Work with addition and subtraction equations.

Draw lines to match.
Subtract to compare.

1.

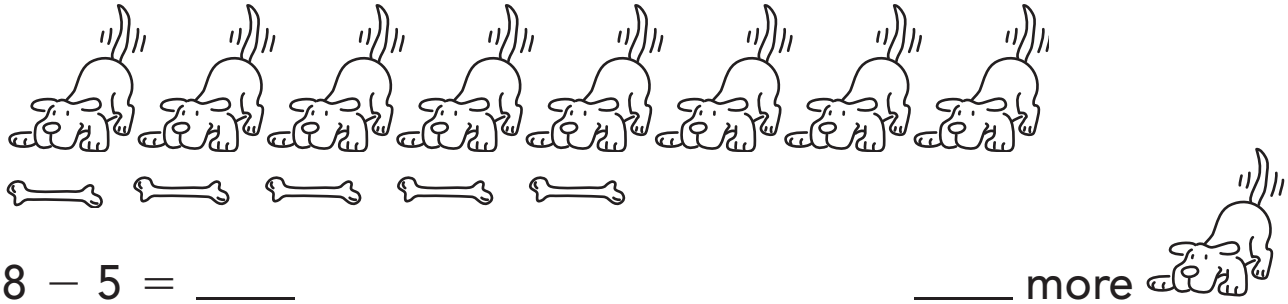

8 − 5 = ____ ____ more

Problem Solving Real World

Draw a picture to show the problem.
Write a subtraction sentence to match your picture.

2. Jo has 4 golf clubs and 2 golf balls. How many fewer golf balls does Jo have?

____ − ____ = ____ ____ fewer

3. WRITE Math Draw pictures to compare to find 8 − 2.

© Houghton Mifflin Harcourt Publishing Company

Lesson Check (1.OA.D.8)

1. Draw lines to match. Subtract to compare.

How many fewer 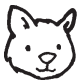 are there?

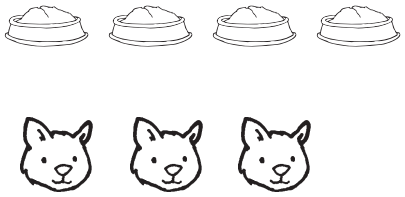

4 − 3 = ____ ____ fewer 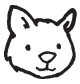

Spiral Review (1.OA.A.1, 1.OA.C.6)

2. Draw the 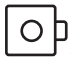 . Write the sum.
What is the sum of 5 and 1?

5 + 1 = ____

3. Write the sum. What is the sum?

$$\begin{array}{r} 4 \\ +\ 5 \\ \hline \end{array}$$

4. How many flowers? Write the number.

4 flowers and 3 flowers ____ flowers

© Houghton Mifflin Harcourt Publishing Company

FOR MORE PRACTICE GO TO THE Personal Math Trainer