Name _____

## Add 10 and More

Common Core **COMMON CORE STANDARD—1.OA.C.6**
*Add and subtract within 20.*

**Draw red ◯ to show 10. Draw yellow ◯ to show the other addend. Write the sum.**

**1.**

$$\begin{array}{r} 10 \\ +\ \ 7 \\ \hline \end{array}$$

| | | | | |
|---|---|---|---|---|
| | | | | |
| | | | | |

**2.**

$$\begin{array}{r} 10 \\ +\ \ 5 \\ \hline \end{array}$$

| | | | | |
|---|---|---|---|---|
| | | | | |
| | | | | |

**Problem Solving** Real World

Draw red and yellow ◯ to solve. Write the addition sentence.

| | | | | |
|---|---|---|---|---|
| | | | | |
| | | | | |

**3.** Linda has 10 toy cars. She gets 6 more cars. How many toy cars does she have now?

____ + ____ = ____ toy cars

**4.** WRITE Math Use pictures or words to explain how you can solve 10 + 6.

© Houghton Mifflin Harcourt Publishing Company

## Lesson Check (1.OA.C.6)

1.

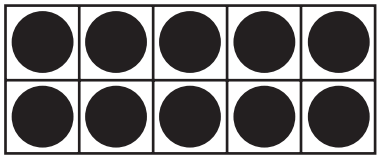

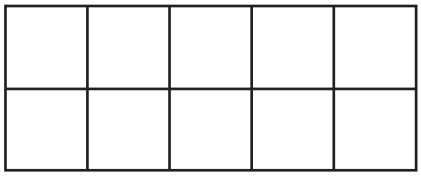

Draw more ● to show the addition fact.
   Then solve.

$$\begin{array}{r} 10 \\ +\ 3 \\ \hline \end{array}$$

2.

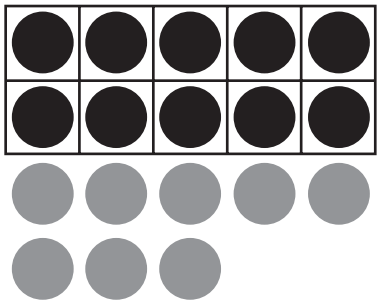

What number sentence does this model show?
   Write the number sentence.

____ + ____ = ____

## Spiral Review (1.OA.A.1)

3. Show three different ways to make 10.
   Write the number sentences.

10 = ____ + ____  10 = ____ + ____  10 = ____ + ____

4.

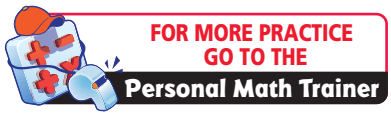

There are 3 large turtles and 1 small turtle.
   How many turtles are there?
   Write the number sentence and how many.

____ turtles

____ ◯ ____ ◯ ____

© Houghton Mifflin Harcourt Publishing Company